Drawing a Pictograph | School Supplies

Sandra works in a school supplies store. Draw a pictograph using the data and the given key.

Stationery Items	
Stationery Item	**Number of Stationery Items**
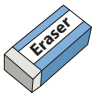 Eraser	18
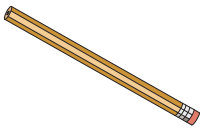 Pencil	9
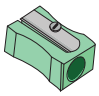 Sharpener	15
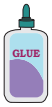 Glue	3
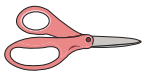 Scissors	6

Supplies Store Graph	
Stationery Item	**Number of Stationery Items**
Eraser	
Pencil	
Sharpener	
Glue	
Scissors	

Key

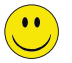 = 3 items

Drawing a Pictograph | School Supplies

Answer key

Sandra works in a school supplies store. Draw a pictograph using the data and the given key.

Stationery Items	
Stationery Item	**Number of Stationery Items**
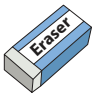 Eraser	18
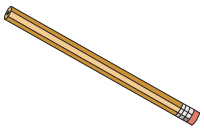 Pencil	9
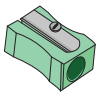 Sharpener	15
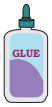 Glue	3
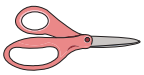 Scissors	6

Supplies Store Graph	
Stationery Item	**Number of Stationery Items**
Eraser	☺ ☺ ☺ ☺ ☺ ☺
Pencil	☺ ☺ ☺
Sharpener	☺ ☺ ☺ ☺ ☺
Glue	☺
Scissors	☺ ☺

Key

☺ = 3 items